OSSC Excise SI

Previous Year Paper (Mains) 17 Oct, 2024 Shift 2

Test Prime

ALL EXAMS, ONE SUBSCRIPTION

40,000+ Mock Tests

Personalised Report Card

Unlimited Re-Attempt

500+ Exam Covered

Previous Year Papers

500% Refund

DOWNLOAD NOW

Adda247 GET IT ON Google Play

Odisha Staff Selection Commission (OSSC)

Govt. of Odisha

Tentative Score

Participant ID	
Participant Name	
Test Center Name	
Test Date	17/10/2024
Test Time	2:00 PM - 5:00 PM
Subject	SI Excise Mains Examination
Marks Obtained	

Section : **General English**

Q.1 Select the most appropriate synonym of the given word.

Fancy

Ans
- ✗ A. Basic
- ✓ B. Elaborate
- ✗ C. Simple
- ✗ D. Plain

Question Type : **MCQ**
Question ID : **630680745665**
Option 1 ID : **6306802922838**
Option 2 ID : **6306802922836**
Option 3 ID : **6306802922837**
Option 4 ID : **6306802922835**
Status : **Answered**
Chosen Option : **B**
Marks : **1**

Q.2 Select the most appropriate option to fill in the blanks.

In the village, a cat and a dog wandered around an old house, while _____ moon cast an eerie glow over _____ entire scene.

Ans
- ✗ A. the; a
- ✗ B. the; an
- ✗ C. an; the
- ✓ D. the; the

Question Type : **MCQ**
Question ID : **6306801047061**
Option 1 ID : **6306804110360**
Option 2 ID : **6306804110361**
Option 3 ID : **6306804110359**
Option 4 ID : **6306804110358**
Status : **Answered**
Chosen Option : **D**
Marks : **1**

Adda247 GET IT ON Google Play

Q.3 **Select the most appropriate option to fill in the blank.**

The instructions for the yoga pose were a bit _____, leaving me unsure if I was doing it correctly or if I needed to adjust my posture.

Ans
A. stretchy
B. sketchy
C. squelchy
D. tetchy

Question Type : **MCQ**
Question ID : **6306801055997**
Option 1 ID : **6306804146499**
Option 2 ID : **6306804146500**
Option 3 ID : **6306804146501**
Option 4 ID : **6306804146498**
Status : **Answered**
Chosen Option : **A**
Marks : **-0.25**

Q.4 **Select the most appropriate meaning of the given proverb.**

Cleanliness is next to godliness.

Ans
A. Cleanliness is not important.
B. Cleanliness is more important than godliness.
C. Godliness depends on cleanliness.
D. Being clean is a virtue close to being godly.

Question Type : **MCQ**
Question ID : **6306801046104**
Option 1 ID : **6306804106503**
Option 2 ID : **6306804106500**
Option 3 ID : **6306804106502**
Option 4 ID : **6306804106501**
Status : **Answered**
Chosen Option : **C**
Marks : **-0.25**

Adda247 GET IT ON Google Play

Q.5 **Select the most appropriate adjective to replace the underlined word in the given sentence.**

The student gave a very <u>hasty</u> answer to the difficult question, showing deep understanding.

Ans

A. careless

B. rushed

C. profound

D. superficial

Question Type : **MCQ**
Question ID : **6306801045103**
Option 1 ID : **6306804102555**
Option 2 ID : **6306804102553**
Option 3 ID : **6306804102554**
Option 4 ID : **6306804102552**
Status : **Answered**
Chosen Option : **B**
Marks : **-0.25**

Q.6 **Select the most appropriate synonym of the given word.**

Mortify

Ans

A. Amortise

B. Rectify

C. Embarrass

D. Ratify

Question Type : **MCQ**
Question ID : **630680764785**
Option 1 ID : **6306802997654**
Option 2 ID : **6306802997651**
Option 3 ID : **6306802997653**
Option 4 ID : **6306802997652**
Status : **Answered**
Chosen Option : **D**
Marks : **-0.25**

Adda247 GET IT ON Google Play

Q.7 Select the most appropriate option to fill in the blank.

The _____ features of the statue were meticulously detailed, capturing the grace and strength of a horse mid-gallop.

Ans
A. feline
B. bovine
C. asinine
D. equine

Question Type : **MCQ**
Question ID : **6306801056025**
Option 1 ID : **6306804146606**
Option 2 ID : **6306804146609**
Option 3 ID : **6306804146607**
Option 4 ID : **6306804146608**
Status : **Answered**
Chosen Option : **C**
Marks : **-0.25**

Q.8 Select the option that expresses the given sentence in direct speech.

Veena told him that she might turn down the job offer.

Ans
A. Veena said to him, "I might turn down the job offer."
B. Veena says to him, "I might turn down the job offer."
C. Veena said to him, "I must turn down the job offer."
D. Veena said to him, "She might turn down the job offer."

Question Type : **MCQ**
Question ID : **630680721883**
Option 1 ID : **6306802828822**
Option 2 ID : **6306802828824**
Option 3 ID : **6306802828825**
Option 4 ID : **6306802828823**
Status : **Answered**
Chosen Option : **A**
Marks : **1**

Q.9 Select the most appropriate option that can substitute the underlined segment in the given sentence.
"Company, fall in!" shouted the sergeant-major.

Ans
A. Stand in a line
B. Keep distance
C. Remain silent
D. Settle differences

Question Type : **MCQ**
Question ID : **63068085781**
Option 1 ID : **630680332585**
Option 2 ID : **630680332587**
Option 3 ID : **630680332584**
Option 4 ID : **630680332586**
Status : **Answered**
Chosen Option : **C**
Marks : **-0.25**

Q.10 Select the most appropriate option to fill in the blank.

Regular exercise and a healthy diet are important _____ measures for maintaining good health.

Ans

A. inventive

B. precipitating

C. accommodating

D. preventive

Question Type : **MCQ**
Question ID : **6306801047088**
Option 1 ID : **6306804110466**
Option 2 ID : **6306804110468**
Option 3 ID : **6306804110467**
Option 4 ID : **6306804110469**
Status : **Answered**
Chosen Option : **C**
Marks : **-0.25**

Q.11 Select the correctly spelt word.

Ans

A. Appaerance

B. Appropriate

C. Applikable

D. Appatizer

Question Type : **MCQ**
Question ID : **630680805592**
Option 1 ID : **6306803156026**
Option 2 ID : **6306803156025**
Option 3 ID : **6306803156028**
Option 4 ID : **6306803156027**
Status : **Answered**
Chosen Option : **B**
Marks : **1**

Q.12 Select the most appropriate option to substitute the underlined word segment in the given sentence.

<u>From the shown picture</u>, it was clear that the landscape was a stunning blend of mountains, rivers and vibrant greenery.

Ans

A. From the shown is picture

B. From the picture shown

C. From the picture was shown

D. From the picture is shown

Question Type : **MCQ**
Question ID : **6306801057210**
Option 1 ID : **6306804151252**
Option 2 ID : **6306804151254**
Option 3 ID : **6306804151253**
Option 4 ID : **6306804151251**
Status : **Answered**
Chosen Option : **B**
Marks : **1**

Adda247 GET IT ON Google Play

Q.13 The following sentence has been divided into parts. One of them may contain an error. Select the part that contains the error from the given options. If you don't find any error, mark 'No error' as your answer.

I recall / you telling me the story of / the seven wiches.

Ans

A. the seven wiches

B. I recall

C. No error

D. you telling me the story of

Question Type : **MCQ**
Question ID : **630680791861**
Option 1 ID : **6306803103102**
Option 2 ID : **6306803103100**
Option 3 ID : **6306803103103**
Option 4 ID : **6306803103101**
Status : **Answered**
Chosen Option : **D**
Marks : **-0.25**

Q.14 Select the INCORRECTLY spelt word in the given sentence.

She was determined to prove her resilence and determination at work.

Ans

A. determination

B. prove

C. determined

D. resilence

Question Type : **MCQ**
Question ID : **630680805609**
Option 1 ID : **6306803156096**
Option 2 ID : **6306803156093**
Option 3 ID : **6306803156094**
Option 4 ID : **6306803156095**
Status : **Answered**
Chosen Option : **D**
Marks : **1**

Q.15 Select the most appropriate meaning of the given proverb.
Two heads are better than one

Ans

A. When something seems wrong, it probably is.

B. When a situation becomes difficult, strong people don't give up; rather they work harder.

C. Free gift is more welcome than the one bought.

D. It is easier to do something as a team than all by yourself.

Question Type : **MCQ**
Question ID : **630680790206**
Option 1 ID : **6306803096609**
Option 2 ID : **6306803096608**
Option 3 ID : **6306803096611**
Option 4 ID : **6306803096610**
Status : **Answered**
Chosen Option : **D**
Marks : **1**

Adda247 GET IT ON Google Play

Q.16 Select the most appropriate pair of homonyms to fill in the blanks.

The students placed _____ backpacks over _____, outside the classroom before sitting for the exam.

Ans

A. there; there

B. their; their

C. their; there

D. there; their

Question Type : **MCQ**
Question ID : **6306801058294**
Option 1 ID : **6306804155555**
Option 2 ID : **6306804155556**
Option 3 ID : **6306804155554**
Option 4 ID : **6306804155557**
Status : **Answered**
Chosen Option : **C**
Marks : **1**

Q.17 Select the most appropriate ANTONYM of the given word.

Rift

Ans

A. Division

B. Union

C. Disconnect

D. Breach

Question Type : **MCQ**
Question ID : **630680805396**
Option 1 ID : **6306803155274**
Option 2 ID : **6306803155275**
Option 3 ID : **6306803155276**
Option 4 ID : **6306803155273**
Status : **Answered**
Chosen Option : **B**
Marks : **1**

Q.18 Select the most appropriate pair of homonyms to fill in the blanks.

Shambhavi found a _____ of the broken vase on the floor, but what she really needed was _____ after the stressful day.

Ans

A. peace; piece

B. piece; piece

C. piece; peace

D. peace; peace

Question Type : **MCQ**
Question ID : **6306801058318**
Option 1 ID : **6306804155651**
Option 2 ID : **6306804155652**
Option 3 ID : **6306804155650**
Option 4 ID : **6306804155653**
Status : **Answered**
Chosen Option : **C**
Marks : **1**

Adda247 GET IT ON Google Play

Q.19 Select the most appropriate meaning of the given proverb.

You can lead a horse to water, but you can't make him drink.

Ans

A. You can have a healthy horse by keeping it hydrated.

B. You can provide opportunities, but you can't force someone to take them or make use of them.

C. You can easily force someone to do something.

D. You can make someone follow your advice.

Question Type : **MCQ**
Question ID : **6306801057289**
Option 1 ID : **6306804151574**
Option 2 ID : **6306804151573**
Option 3 ID : **6306804151571**
Option 4 ID : **6306804151572**
Status : **Answered**
Chosen Option : **B**
Marks : **1**

Q.20 Select the option that expresses the given sentence in indirect speech.

She said to me, 'Are you going to the college?'

Ans

A. She asked me if I am going to the college.

B. She asked me if I was going to the college.

C. She asked me if you are going to the college.

D. She told me if I am going to the college.

Question Type : **MCQ**
Question ID : **630680790357**
Option 1 ID : **6306803097204**
Option 2 ID : **6306803097206**
Option 3 ID : **6306803097205**
Option 4 ID : **6306803097207**
Status : **Answered**
Chosen Option : **C**
Marks : **-0.25**

Q.21 Fill in the blanks with the most suitable word from the given options.

Some of the cubs were very naughty and _____ zookeeper found it extremely difficult to tame them.

Ans

A. an

B. the

C. a few

D. a

Question Type : **MCQ**
Question ID : **63068084614**
Option 1 ID : **630680327994**
Option 2 ID : **630680327993**
Option 3 ID : **630680327995**
Option 4 ID : **630680327992**
Status : **Answered**
Chosen Option : **C**
Marks : **-0.25**

Q.22 Select the most appropriate option to substitute the underlined word segment in the given sentence.

In the <u>midst of the stressing situation</u>, Naina managed to stay calm and focused, guiding everyone through the chaos with steady reassurance.

Ans

A. midst of a stressed case

B. midst of a stressing case

C. midst of a stressful situation

D. midst of a stressed situation

Question Type : **MCQ**
Question ID : **6306801057235**
Option 1 ID : **6306804151353**
Option 2 ID : **6306804151354**
Option 3 ID : **6306804151352**
Option 4 ID : **6306804151351**
Status : **Answered**
Chosen Option : **D**
Marks : **-0.25**

Q.23 Select the most appropriate synonym of the given word.

Apparent

Ans

A. Ambiguous

B. Clear

C. Hidden

D. Complex

Question Type : **MCQ**
Question ID : **630680745655**
Option 1 ID : **6306802922798**
Option 2 ID : **6306802922795**
Option 3 ID : **6306802922796**
Option 4 ID : **6306802922797**
Status : **Answered**
Chosen Option : **B**
Marks : **1**

Q.24 Select the most appropriate meaning of the given idiom.

Hit the books

Ans

A. To organise a bookshelf

B. To begin studying

C. To read for pleasure

D. To hit someone with a book

Question Type : **MCQ**
Question ID : **6306801046155**
Option 1 ID : **6306804106719**
Option 2 ID : **6306804106717**
Option 3 ID : **6306804106716**
Option 4 ID : **6306804106718**
Status : **Answered**
Chosen Option : **C**
Marks : **-0.25**

Adda247 GET IT ON Google Play

Q.25 Select the most appropriate homonym of the given word.

Check

Ans

A. Cheque

B. Chalk

C. Chick

D. Cheek

Question Type : **MCQ**
Question ID : **63068078089**
Option 1 ID : **630680302419**
Option 2 ID : **630680302418**
Option 3 ID : **630680302417**
Option 4 ID : **630680302420**
Status : **Answered**
Chosen Option : **A**
Marks : **1**

Adda247

Adda247 GET IT ON Google Play

Comprehension:

Read the given passage and answer the questions that follow.

Red pandas and giant pandas share a similar name—and a love for bamboo—but they aren't closely related. Scientists think that red pandas are more closely related to weasels, raccoons and skunks. And while giant pandas spend most of their time plodding around on the ground looking for food, red pandas spend about 90 per cent of their time in the trees in the misty mountains of Nepal, Myanmar and central China, where they live.

Spending time in trees is how these animals avoid predators, such as snow leopards. Their reddish coats and white face markings provide camouflage in the red-brown moss and white lichen of trees where they live. About the only time red pandas go to the ground is to, um, go. And they scamper down tree trunks headfirst. How? They rotate their ankles 180 degrees—that's like being able to turn your foot backwards. The move gives their curved claws a better angle to hang on to the bark. Red pandas lick themselves clean, just like house cats do. Newborns hardly have any fur on the bottoms of their feet. The fur grows as they get older. Red pandas wrap their tails around themselves to keep warm in their chilly habitat. They eat about 20,000 bamboo leaves every day.

Red pandas are endangered. Their forest homes are being cut down, and poachers hunt them for their fur. And their adorableness might put them in more danger since they're ideal targets for illegal pet trade.

Luckily, people are trying to help. For instance, the Red Panda Network hires local people to be forest guardians. These panda pals keep watch over the red pandas in Nepal, replant bamboo and help paying tourists observe them without disturbing the creatures. Other organisations are using high-tech methods to track poachers. By taking a DNA sample from a red panda rescued from the black market, conservationists can learn where the animals are being taken from.

SubQuestion No : 26

Q.26 Which of the following is a correct fact from the passage?

Ans

A. Red Pandas use their reddish coats and white face markings to camouflage.

B. Red Pandas spend most of their time on the forest ground looking for food.

C. Red Pandas are closely related to Giant Pandas and share a diet of bamboo.

D. Red Pandas cannot be kept as pets and hence are not a part of the illegal pet trade.

Question Type : **MCQ**
Question ID : **630680800091**
Option 1 ID : **6306803135180**
Option 2 ID : **6306803135178**
Option 3 ID : **6306803135177**
Option 4 ID : **6306803135179**
Status : **Answered**
Chosen Option : **A**
Marks : **1**

Adda247 GET IT ON Google Play

Comprehension:

Read the given passage and answer the questions that follow.

Red pandas and giant pandas share a similar name—and a love for bamboo—but they aren't closely related. Scientists think that red pandas are more closely related to weasels, raccoons and skunks. And while giant pandas spend most of their time plodding around on the ground looking for food, red pandas spend about 90 per cent of their time in the trees in the misty mountains of Nepal, Myanmar and central China, where they live.

Spending time in trees is how these animals avoid predators, such as snow leopards. Their reddish coats and white face markings provide camouflage in the red-brown moss and white lichen of trees where they live. About the only time red pandas go to the ground is to, um, go. And they scamper down tree trunks headfirst. How? They rotate their ankles 180 degrees—that's like being able to turn your foot backwards. The move gives their curved claws a better angle to hang on to the bark. Red pandas lick themselves clean, just like house cats do. Newborns hardly have any fur on the bottoms of their feet. The fur grows as they get older. Red pandas wrap their tails around themselves to keep warm in their chilly habitat. They eat about 20,000 bamboo leaves every day.

Red pandas are endangered. Their forest homes are being cut down, and poachers hunt them for their fur. And their adorableness might put them in more danger since they're ideal targets for illegal pet trade.

Luckily, people are trying to help. For instance, the Red Panda Network hires local people to be forest guardians. These panda pals keep watch over the red pandas in Nepal, replant bamboo and help paying tourists observe them without disturbing the creatures. Other organisations are using high-tech methods to track poachers. By taking a DNA sample from a red panda rescued from the black market, conservationists can learn where the animals are being taken from.

SubQuestion No : 27

Q.27 Which of the following best summarises the passage?

Ans

A. Red pandas are closely related to raccoons and weasels and spend most of their time avoiding predators.

B. Red pandas have unique adaptations for living in trees and are primarily bamboo eaters.

C. Red pandas have distinctive red coats and live in the misty mountains of Nepal, Myanmar and central China.

D. Red pandas live primarily in trees, have unique physical adaptations and face threats from habitat loss and poaching, with conservation efforts underway to protect them.

Question Type : **MCQ**
Question ID : **630680800092**
Option 1 ID : **6306803135183**
Option 2 ID : **6306803135181**
Option 3 ID : **6306803135184**
Option 4 ID : **6306803135182**
Status : **Answered**
Chosen Option : **D**
Marks : **1**

Adda247 GET IT ON Google Play

Comprehension:

Read the given passage and answer the questions that follow.

Red pandas and giant pandas share a similar name—and a love for bamboo—but they aren't closely related. Scientists think that red pandas are more closely related to weasels, raccoons and skunks. And while giant pandas spend most of their time plodding around on the ground looking for food, red pandas spend about 90 per cent of their time in the trees in the misty mountains of Nepal, Myanmar and central China, where they live.

Spending time in trees is how these animals avoid predators, such as snow leopards. Their reddish coats and white face markings provide camouflage in the red-brown moss and white lichen of trees where they live. About the only time red pandas go to the ground is to, um, go. And they scamper down tree trunks headfirst. How? They rotate their ankles 180 degrees—that's like being able to turn your foot backwards. The move gives their curved claws a better angle to hang on to the bark. Red pandas lick themselves clean, just like house cats do. Newborns hardly have any fur on the bottoms of their feet. The fur grows as they get older. Red pandas wrap their tails around themselves to keep warm in their chilly habitat. They eat about 20,000 bamboo leaves every day.

Red pandas are endangered. Their forest homes are being cut down, and poachers hunt them for their fur. And their adorableness might put them in more danger since they're ideal targets for illegal pet trade.

Luckily, people are trying to help. For instance, the Red Panda Network hires local people to be forest guardians. These panda pals keep watch over the red pandas in Nepal, replant bamboo and help paying tourists observe them without disturbing the creatures. Other organisations are using high-tech methods to track poachers. By taking a DNA sample from a red panda rescued from the black market, conservationists can learn where the animals are being taken from.

SubQuestion No : 28

Q.28 What does the word 'plodding' given in the passage mean?

Ans

A. Climbing rapidly

B. Walking slowly

C. Eating slowly

D. Sleeping for long hours

Question Type : **MCQ**
Question ID : **630680800093**
Option 1 ID : **6306803135188**
Option 2 ID : **6306803135185**
Option 3 ID : **6306803135186**
Option 4 ID : **6306803135187**
Status : **Answered**
Chosen Option : **D**
Marks : **-0.25**

Adda247 GET IT ON Google Play

Comprehension:

Read the given passage and answer the questions that follow.

Red pandas and giant pandas share a similar name—and a love for bamboo—but they aren't closely related. Scientists think that red pandas are more closely related to weasels, raccoons and skunks. And while giant pandas spend most of their time plodding around on the ground looking for food, red pandas spend about 90 per cent of their time in the trees in the misty mountains of Nepal, Myanmar and central China, where they live.

Spending time in trees is how these animals avoid predators, such as snow leopards. Their reddish coats and white face markings provide camouflage in the red-brown moss and white lichen of trees where they live. About the only time red pandas go to the ground is to, um, go. And they scamper down tree trunks headfirst. How? They rotate their ankles 180 degrees—that's like being able to turn your foot backwards. The move gives their curved claws a better angle to hang on to the bark. Red pandas lick themselves clean, just like house cats do. Newborns hardly have any fur on the bottoms of their feet. The fur grows as they get older. Red pandas wrap their tails around themselves to keep warm in their chilly habitat. They eat about 20,000 bamboo leaves every day.

Red pandas are endangered. Their forest homes are being cut down, and poachers hunt them for their fur. And their adorableness might put them in more danger since they're ideal targets for illegal pet trade.

Luckily, people are trying to help. For instance, the Red Panda Network hires local people to be forest guardians. These panda pals keep watch over the red pandas in Nepal, replant bamboo and help paying tourists observe them without disturbing the creatures. Other organisations are using high-tech methods to track poachers. By taking a DNA sample from a red panda rescued from the black market, conservationists can learn where the animals are being taken from.

SubQuestion No : 29

Q.29 Identify the word from the passage that means 'a person who hunts or catches game or fish illegally'.

Ans

A. Camouflage

B. Conservationists

C. Poachers

D. Guardians

Question Type : **MCQ**
Question ID : **630680800094**
Option 1 ID : **6306803135192**
Option 2 ID : **6306803135189**
Option 3 ID : **6306803135191**
Option 4 ID : **6306803135190**
Status : **Answered**
Chosen Option : **C**
Marks : **1**

Adda247 GET IT ON Google Play

Comprehension:

Read the given passage and answer the questions that follow.

Red pandas and giant pandas share a similar name—and a love for bamboo—but they aren't closely related. Scientists think that red pandas are more closely related to weasels, raccoons and skunks. And while giant pandas spend most of their time plodding around on the ground looking for food, red pandas spend about 90 per cent of their time in the trees in the misty mountains of Nepal, Myanmar and central China, where they live.

Spending time in trees is how these animals avoid predators, such as snow leopards. Their reddish coats and white face markings provide camouflage in the red-brown moss and white lichen of trees where they live. About the only time red pandas go to the ground is to, um, go. And they scamper down tree trunks headfirst. How? They rotate their ankles 180 degrees—that's like being able to turn your foot backwards. The move gives their curved claws a better angle to hang on to the bark. Red pandas lick themselves clean, just like house cats do. Newborns hardly have any fur on the bottoms of their feet. The fur grows as they get older. Red pandas wrap their tails around themselves to keep warm in their chilly habitat. They eat about 20,000 bamboo leaves every day.

Red pandas are endangered. Their forest homes are being cut down, and poachers hunt them for their fur. And their adorableness might put them in more danger since they're ideal targets for illegal pet trade.

Luckily, people are trying to help. For instance, the Red Panda Network hires local people to be forest guardians. These panda pals keep watch over the red pandas in Nepal, replant bamboo and help paying tourists observe them without disturbing the creatures. Other organisations are using high-tech methods to track poachers. By taking a DNA sample from a red panda rescued from the black market, conservationists can learn where the animals are being taken from.

SubQuestion No : 30

Q.30 What unique adaptation allows red pandas to descend trees headfirst?

Ans

A. Their long tails provide balance.

B. They can rotate their ankles 180 degrees.

C. Their sharp teeth help them grip the bark.

D. They have sticky pads on their feet.

Question Type : **MCQ**
Question ID : **630680800090**
Option 1 ID : **6306803135173**
Option 2 ID : **6306803135175**
Option 3 ID : **6306803135176**
Option 4 ID : **6306803135174**
Status : **Answered**
Chosen Option : **B**
Marks : **1**

Adda247 GET IT ON Google Play

Comprehension:

Read the given passage and answer the questions that follow.

A group of 178 men, all sharing the name Tanaka Hirokazu, convened in Tokyo on Saturday to break the Guinness World Record for the largest gathering of people with the same first and last name. The successful record attempt was organised by the Tanaka Hirokazu association. This group was established by a guy called Tanaka Hirokazu in 1994. Mr. Tanaka's inspiration came from seeing a namesake of his drafted into a professional Japanese baseball team. Ex-baseball player Tanaka Hirokazu was also part of Saturday's record meeting. The 178 new record holders span the generations, with the youngest being three years old, and the eldest being an octogenarian.

Association leader Tanaka Hirokazu, 53, was elated at breaking the world record. His association had tried twice before, in 2011 and 2017, to break the record. These attempts were thwarted largely because of the association's insistence on all participants having to have the same Chinese characters (kanji) in their name. Saturday's meeting had a more lenient criterion. The association deemed that anyone with the name Hirokazu Tanaka was eligible, regardless of the kanji used to spell their name. Mr. Tanaka reflected on his world-beating achievement. He told reporters: "I never expected we would achieve such a ridiculous record." He added that the 178 Tanakas had 'set an example of silliness'.

SubQuestion No : 31

Q.31 Which of the following best summarises the passage?

Ans

A. Ex-baseball player Tanaka Hirokazu led a meeting of his namesakes, resulting in a new world record.

B. The Tanaka Hirokazu association organised a meeting in Tokyo to celebrate the history of the name.

C. The Tanaka Hirokazu association, founded in 1994, had a humorous meeting in Tokyo, where they broke the world record for the largest gathering of namesakes after two previous attempts.

D. A group of people named Tanaka Hirokazu gathered in Tokyo and successfully broke the Guinness World Record for the largest gathering of people with the same name.

Question Type : **MCQ**
Question ID : **630680798764**
Option 1 ID : **6306803129906**
Option 2 ID : **6306803129904**
Option 3 ID : **6306803129907**
Option 4 ID : **6306803129905**
Status : **Answered**
Chosen Option : **D**
Marks : **1**

Adda247 GET IT ON Google Play

Comprehension:

Read the given passage and answer the questions that follow.

A group of 178 men, all sharing the name Tanaka Hirokazu, convened in Tokyo on Saturday to break the Guinness World Record for the largest gathering of people with the same first and last name. The successful record attempt was organised by the Tanaka Hirokazu association. This group was established by a guy called Tanaka Hirokazu in 1994. Mr. Tanaka's inspiration came from seeing a namesake of his drafted into a professional Japanese baseball team. Ex-baseball player Tanaka Hirokazu was also part of Saturday's record meeting. The 178 new record holders span the generations, with the youngest being three years old, and the eldest being an octogenarian.

Association leader Tanaka Hirokazu, 53, was elated at breaking the world record. His association had tried twice before, in 2011 and 2017, to break the record. These attempts were thwarted largely because of the association's insistence on all participants having to have the same Chinese characters (kanji) in their name. Saturday's meeting had a more lenient criterion. The association deemed that anyone with the name Hirokazu Tanaka was eligible, regardless of the kanji used to spell their name. Mr. Tanaka reflected on his world-beating achievement. He told reporters: "I never expected we would achieve such a ridiculous record." He added that the 178 Tanakas had 'set an example of silliness'.

SubQuestion No : 32

Q.32 What can be inferred about the previous attempts by the Tanaka Hirokazu association to break the record?

Ans

A. They were never completed due to poor organisation.

B. They succeeded but were not officially recognised.

C. They were unsuccessful due to a lack of interest.

D. They failed mainly because of strict naming criteria.

Question Type : **MCQ**
Question ID : **630680798763**
Option 1 ID : **6306803129903**
Option 2 ID : **6306803129902**
Option 3 ID : **6306803129900**
Option 4 ID : **6306803129901**
Status : **Answered**
Chosen Option : **D**
Marks : **1**

Adda247 GET IT ON Google Play

Comprehension:

Read the given passage and answer the questions that follow.

A group of 178 men, all sharing the name Tanaka Hirokazu, convened in Tokyo on Saturday to break the Guinness World Record for the largest gathering of people with the same first and last name. The successful record attempt was organised by the Tanaka Hirokazu association. This group was established by a guy called Tanaka Hirokazu in 1994. Mr. Tanaka's inspiration came from seeing a namesake of his drafted into a professional Japanese baseball team. Ex-baseball player Tanaka Hirokazu was also part of Saturday's record meeting. The 178 new record holders span the generations, with the youngest being three years old, and the eldest being an octogenarian.

Association leader Tanaka Hirokazu, 53, was elated at breaking the world record. His association had tried twice before, in 2011 and 2017, to break the record. These attempts were thwarted largely because of the association's insistence on all participants having to have the same Chinese characters (kanji) in their name. Saturday's meeting had a more lenient criterion. The association deemed that anyone with the name Hirokazu Tanaka was eligible, regardless of the kanji used to spell their name. Mr. Tanaka reflected on his world-beating achievement. He told reporters: "I never expected we would achieve such a ridiculous record." He added that the 178 Tanakas had 'set an example of silliness'.

SubQuestion No : 33

Q.33 Which of the following is the best antonym for 'elated' as used in the passage?

Ans

A. jubilant

B. thrilled

C. disappointed

D. cheerful

Question Type : **MCQ**
Question ID : **630680798765**
Option 1 ID : **6306803129908**
Option 2 ID : **6306803129909**
Option 3 ID : **6306803129910**
Option 4 ID : **6306803129911**
Status : **Answered**
Chosen Option : **C**
Marks : **1**

Adda247 GET IT ON Google Play

Comprehension:

Read the given passage and answer the questions that follow.

A group of 178 men, all sharing the name Tanaka Hirokazu, convened in Tokyo on Saturday to break the Guinness World Record for the largest gathering of people with the same first and last name. The successful record attempt was organised by the Tanaka Hirokazu association. This group was established by a guy called Tanaka Hirokazu in 1994. Mr. Tanaka's inspiration came from seeing a namesake of his drafted into a professional Japanese baseball team. Ex-baseball player Tanaka Hirokazu was also part of Saturday's record meeting. The 178 new record holders span the generations, with the youngest being three years old, and the eldest being an octogenarian.

Association leader Tanaka Hirokazu, 53, was elated at breaking the world record. His association had tried twice before, in 2011 and 2017, to break the record. These attempts were thwarted largely because of the association's insistence on all participants having to have the same Chinese characters (kanji) in their name. Saturday's meeting had a more lenient criterion. The association deemed that anyone with the name Hirokazu Tanaka was eligible, regardless of the kanji used to spell their name. Mr. Tanaka reflected on his world-beating achievement. He told reporters: "I never expected we would achieve such a ridiculous record." He added that the 178 Tanakas had 'set an example of silliness'.

SubQuestion No : 34

Q.34 What does the word 'namesake' in the context of the passage most closely mean?

Ans

A. a relative with the same last name

B. a professional athlete

C. a person with the same name

D. a member of the same association

Question Type : **MCQ**
Question ID : **630680798766**
Option 1 ID : **6306803129912**
Option 2 ID : **6306803129915**
Option 3 ID : **6306803129913**
Option 4 ID : **6306803129914**
Status : **Answered**
Chosen Option : **B**
Marks : **-0.25**

Adda247

Adda247 GET IT ON Google Play

Comprehension:

Read the given passage and answer the questions that follow.

A group of 178 men, all sharing the name Tanaka Hirokazu, convened in Tokyo on Saturday to break the Guinness World Record for the largest gathering of people with the same first and last name. The successful record attempt was organised by the Tanaka Hirokazu association. This group was established by a guy called Tanaka Hirokazu in 1994. Mr. Tanaka's inspiration came from seeing a namesake of his drafted into a professional Japanese baseball team. Ex-baseball player Tanaka Hirokazu was also part of Saturday's record meeting. The 178 new record holders span the generations, with the youngest being three years old, and the eldest being an octogenarian.

Association leader Tanaka Hirokazu, 53, was elated at breaking the world record. His association had tried twice before, in 2011 and 2017, to break the record. These attempts were thwarted largely because of the association's insistence on all participants having to have the same Chinese characters (kanji) in their name. Saturday's meeting had a more lenient criterion. The association deemed that anyone with the name Hirokazu Tanaka was eligible, regardless of the kanji used to spell their name. Mr. Tanaka reflected on his world-beating achievement. He told reporters: "I never expected we would achieve such a ridiculous record." He added that the 178 Tanakas had 'set an example of silliness'.

SubQuestion No : 35

Q.35 Which of the following is the most suitable title for the passage?

Ans

A. The Largest Gathering of Tanaka Hirokazu's

B. Guinness World Record for Most Common Names

C. Ex-baseball Player Tanaka Hirokazu's Reunion

D. Tanaka Hirokazu Association's Historic Meeting

Question Type : **MCQ**
Question ID : **630680798762**
Option 1 ID : **6306803129898**
Option 2 ID : **6306803129896**
Option 3 ID : **6306803129899**
Option 4 ID : **6306803129897**
Status : **Answered**
Chosen Option : **C**
Marks : **-0.25**

Section : **Odia Language**

Adda247 GET IT ON Google Play

Q.1

Ans

A.

B.

C.

D.

Question Type : **MCQ**
Question ID : **6306801126955**
Option 1 ID : **6306804428014**
Option 2 ID : **6306804428016**
Option 3 ID : **6306804428015**
Option 4 ID : **6306804428017**
Status : **Answered**
Chosen Option : **B**
Marks : **1**

Q.2

Ans

A.

B.

C.

D.

Question Type : **MCQ**
Question ID : **6306801125652**
Option 1 ID : **6306804422806**
Option 2 ID : **6306804422805**
Option 3 ID : **6306804422807**
Option 4 ID : **6306804422808**
Status : **Answered**
Chosen Option : **C**
Marks : **1**

Adda247 GET IT ON Google Play

Q.3

Ans

A.

B.

C.

D.

Question Type : **MCQ**
Question ID : **6306801100948**
Option 1 ID : **6306804325039**
Option 2 ID : **6306804325041**
Option 3 ID : **6306804325042**
Option 4 ID : **6306804325040**
Status : **Answered**
Chosen Option : **D**
Marks : **1**

Q.4

Ans

A. ଛୋଟର ତୋଡ ଟାଣ।

B.

C.

D.

Question Type : **MCQ**
Question ID : **6306801126965**
Option 1 ID : **6306804428054**
Option 2 ID : **6306804428055**
Option 3 ID : **6306804428057**
Option 4 ID : **6306804428056**
Status : **Answered**
Chosen Option : **D**
Marks : **1**

Adda247 GET IT ON Google Play

Q.5

Ans

A.

B.

C.

D.

Question Type : **MCQ**
Question ID : **6306801101982**
Option 1 ID : **6306804329168**
Option 2 ID : **6306804329167**
Option 3 ID : **6306804329165**
Option 4 ID : **6306804329166**
Status : **Answered**
Chosen Option : **B**
Marks : **-0.25**

Q.6

Ans

A.

B.

C.

D.

Question Type : **MCQ**
Question ID : **6306801100959**
Option 1 ID : **6306804325083**
Option 2 ID : **6306804325085**
Option 3 ID : **6306804325086**
Option 4 ID : **6306804325084**
Status : **Answered**
Chosen Option : **D**
Marks : **1**

Adda247 GET IT ON Google Play

Q.7

Ans

A.

B.

C.

D.

Question Type : **MCQ**
Question ID : **6306801148487**
Option 1 ID : **6306804514029**
Option 2 ID : **6306804514028**
Option 3 ID : **6306804514026**
Option 4 ID : **6306804514027**
Status : **Answered**
Chosen Option : **B**
Marks : **1**

Q.8

Ans

A.

B.

C.

D.

Question Type : **MCQ**
Question ID : **6306801122123**
Option 1 ID : **6306804408795**
Option 2 ID : **6306804408793**
Option 3 ID : **6306804408794**
Option 4 ID : **6306804408796**
Status : **Answered**
Chosen Option : **B**
Marks : **1**

Adda247 GET IT ON Google Play

Q.9

Ans

A.

B.

C.

D.

Question Type : **MCQ**
Question ID : **6306801148138**
Option 1 ID : **6306804512649**
Option 2 ID : **6306804512648**
Option 3 ID : **6306804512646**
Option 4 ID : **6306804512647**
Status : **Answered**
Chosen Option : **B**
Marks : **1**

Q.10

Ans

A. ଜିନ୍

B.

C.

D.

Question Type : **MCQ**
Question ID : **6306801100953**
Option 1 ID : **6306804325060**
Option 2 ID : **6306804325062**
Option 3 ID : **6306804325061**
Option 4 ID : **6306804325059**
Status : **Answered**
Chosen Option : **A**
Marks : **1**

Adda247 GET IT ON Google Play

Q.11

Ans

A.

B.

C.

D.

Question Type : **MCQ**
Question ID : **6306801122551**
Option 1 ID : **6306804410441**
Option 2 ID : **6306804410440**
Option 3 ID : **6306804410442**
Option 4 ID : **6306804410443**
Status : **Answered**
Chosen Option : **B**
Marks : **1**

Q.12 ଲିଖିତ ଇଂରାଜୀ ବାକ୍ୟଟିର ସର୍ବୋତ୍କୃଷ୍ଟ ଓଡ଼ିଆ ଅନୁବାଦଟି ଚୟନ କର ।

Ans

A.

B.

C.

D.

Question Type : **MCQ**
Question ID : **6306801122134**
Option 1 ID : **6306804408837**
Option 2 ID : **6306804408838**
Option 3 ID : **6306804408840**
Option 4 ID : **6306804408839**
Status : **Answered**
Chosen Option : **D**
Marks : **1**

Adda247 GET IT ON Google Play

Q.13

Ans

A.

B.

C.

D.

Question Type : **MCQ**
Question ID : **6306801104700**
Option 1 ID : **6306804339329**
Option 2 ID : **6306804339331**
Option 3 ID : **6306804339330**
Option 4 ID : **6306804339332**
Status : **Answered**
Chosen Option : **A**
Marks : **1**

Q.14

ଲିଖିତ ଇଂରାଜୀ ବାକ୍ୟଟିର ସର୍ବୋତ୍କୃଷ୍ଟ ଓଡ଼ିଆ ଅନୁବାଦଟି ଚୟନ କର ।

e book that I am reading is a travelogue

Ans

A.

B.

C.

D.

Question Type : **MCQ**
Question ID : **6306801148266**
Option 1 ID : **6306804513154**
Option 2 ID : **6306804513155**
Option 3 ID : **6306804513157**
Option 4 ID : **6306804513156**
Status : **Answered**
Chosen Option : **D**
Marks : **1**

Adda247 GET IT ON Google Play

Q.15

Ans

A.

B.

C.

D.

Question Type : **MCQ**
Question ID : **6306801148158**
Option 1 ID : **6306804512741**
Option 2 ID : **6306804512738**
Option 3 ID : **6306804512739**
Option 4 ID : **6306804512740**
Status : **Answered**
Chosen Option : **D**
Marks : **1**

Q.16

ନିମ୍ନଲିଖିତ ଇଂରାଜୀ ବାକ୍ୟଟିର ସର୍ବୋତ୍କୃଷ୍ଟ ଓଡ଼ିଆ ଅନୁବାଦଟି ଚୟନ କର ।

:er clouds comes fair weather.

Ans

A.

B.

C.

D.

Question Type : **MCQ**
Question ID : **6306801148444**
Option 1 ID : **6306804513857**
Option 2 ID : **6306804513855**
Option 3 ID : **6306804513856**
Option 4 ID : **6306804513854**
Status : **Answered**
Chosen Option : **D**
Marks : **1**

Adda247 GET IT ON Google Play

Q.17

Ans

A.

B.

C.

D.

Question Type : **MCQ**
Question ID : **6306801102036**
Option 1 ID : **6306804329381**
Option 2 ID : **6306804329383**
Option 3 ID : **6306804329384**
Option 4 ID : **6306804329382**
Status : **Answered**
Chosen Option : **A**
Marks : **1**

Q.18 ଲିଖିତ ଇଂରାଜୀ ବାକ୍ୟଟିର ସର୍ବୋତ୍କୃଷ୍ଟ ଓଡ଼ିଆ ଅନୁବାଦଟି ଚୟନ କର ।

' watch has been stolen.

Ans

A.

B.

C.

D.

Question Type : **MCQ**
Question ID : **6306801148213**
Option 1 ID : **6306804512946**
Option 2 ID : **6306804512949**
Option 3 ID : **6306804512947**
Option 4 ID : **6306804512948**
Status : **Answered**
Chosen Option : **D**
Marks : **1**

Adda247 GET IT ON Google Play

Q.19

Ans

A.

B.

C.

D.

Question Type : **MCQ**
Question ID : **6306801122464**
Option 1 ID : **6306804410098**
Option 2 ID : **6306804410099**
Option 3 ID : **6306804410096**
Option 4 ID : **6306804410097**
Status : **Answered**
Chosen Option : **C**
Marks : **1**

Q.20

ଶବ୍ଦଟି ବାଛି ଶୂନ୍ୟସ୍ଥାନ ପୂରଣ କର ।

Ans

A.

B.

C.

D.

Question Type : **MCQ**
Question ID : **6306801147650**
Option 1 ID : **6306804510701**
Option 2 ID : **6306804510700**
Option 3 ID : **6306804510698**
Option 4 ID : **6306804510699**
Status : **Answered**
Chosen Option : **D**
Marks : **-0.25**

Adda247 GET IT ON Google Play

Comprehension:

SubQuestion No : 21

Q.21

Ans A.

'ଠାରେ ମାତୃଗର୍ଭରୁ ପଡ଼ି ଭୂମି ସ୍ପର୍ଶ କରିବା ସହ ତା'ର ରୂପ, ରସ, ଗନ୍ଧ, ସ୍ପର୍ଶ ପ୍ରଥମେ ପାଉ ।

B.

C.

D.

Question Type : **MCQ**
Question ID : **6306801156702**
Option 1 ID : **6306804546054**
Option 2 ID : **6306804546053**
Option 3 ID : **6306804546052**
Option 4 ID : **6306804546055**
Status : **Answered**
Chosen Option : **A**
Marks : **1**

Adda247 GET IT ON Google Play

Comprehension:

SubQuestion No : 22

Q.22

Ans

A. ଭୌଗଳିକ ସୀମା ନିର୍ଦ୍ଧାରଣ ।

B.

C.

D.

Question Type : **MCQ**
Question ID : **6306801156699**
Option 1 ID : **6306804546040**
Option 2 ID : **6306804546043**
Option 3 ID : **6306804546042**
Option 4 ID : **6306804546041**
Status : **Answered**
Chosen Option : **D**
Marks : **1**

Adda247 GET IT ON Google Play

Comprehension:

SubQuestion No : 23

Q.23

Ans

A.

B.

C.

D.

Question Type : **MCQ**
Question ID : **6306801156701**
Option 1 ID : **6306804546051**
Option 2 ID : **6306804546050**
Option 3 ID : **6306804546048**
Option 4 ID : **6306804546049**
Status : **Answered**
Chosen Option : **C**
Marks : **-0.25**

Comprehension:

SubQuestion No : 24

Q.24

Ans

A. [illegible]

B.

C.

D.

Question Type : **MCQ**
Question ID : **6306801156700**
Option 1 ID : **6306804546045**
Option 2 ID : **6306804546047**
Option 3 ID : **6306804546046**
Option 4 ID : **6306804546044**
Status : **Answered**
Chosen Option : **D**
Marks : **1**

Comprehension:

SubQuestion No : 25

Q.25

Ans

A. ।ତା ବୋଧମୂଳକ

B.

C.

D.

Question Type : **MCQ**
Question ID : **6306801156703**
Option 1 ID : **6306804546057**
Option 2 ID : **6306804546059**
Option 3 ID : **6306804546056**
Option 4 ID : **6306804546058**
Status : **Answered**
Chosen Option : **B**
Marks : **1**

Adda247 GET IT ON Google Play

Comprehension:

SubQuestion No : 26

Q.26

Ans

A.

B.

C. ଛି ଭାବନାରୁ

D.

Question Type : **MCQ**
Question ID : **6306801157235**
Option 1 ID : **6306804548113**
Option 2 ID : **6306804548112**
Option 3 ID : **6306804548111**
Option 4 ID : **6306804548110**
Status : **Answered**
Chosen Option : **A**
Marks : **1**

Adda247 GET IT ON Google Play

Comprehension:

SubQuestion No : 27

Q.27

Ans

A.

B.

C. ରସିକ, ଜ୍ଞାନୀ, ମାନି ହେବା ଉଚିତ୍।

D.

Question Type : **MCQ**
Question ID : **6306801157233**
Option 1 ID : **6306804548105**
Option 2 ID : **6306804548103**
Option 3 ID : **6306804548102**
Option 4 ID : **6306804548104**
Status : **Answered**
Chosen Option : **B**
Marks : **1**

Adda247 GET IT ON Google Play

Comprehension:

SubQuestion No : 28

Q.28

Ans

A.

B.

C. 1 ହେବା ପାଇଁ ସାଧନ କରିବାକୁ ପଡ଼ିବ।

D.

Question Type : **MCQ**
Question ID : **6306801157234**
Option 1 ID : **6306804548106**
Option 2 ID : **6306804548107**
Option 3 ID : **6306804548109**
Option 4 ID : **6306804548108**
Status : **Answered**
Chosen Option : **D**
Marks : **1**

Comprehension:

SubQuestion No : 29

Q.29

Ans

A.

B.

C. କିୟ ହୋଇ ଉଠନ୍ତା

D.

Question Type : **MCQ**
Question ID : **6306801157236**
Option 1 ID : **6306804548114**
Option 2 ID : **6306804548115**
Option 3 ID : **6306804548117**
Option 4 ID : **6306804548116**
Status : **Answered**
Chosen Option : **B**
Marks : **1**

Adda247 GET IT ON Google Play

Comprehension:

SubQuestion No : 30

Q.30

Ans

A.

B.

C.

D.

Question Type : **MCQ**
Question ID : **6306801157232**
Option 1 ID : **6306804548101**
Option 2 ID : **6306804548098**
Option 3 ID : **6306804548099**
Option 4 ID : **6306804548100**
Status : **Answered**
Chosen Option : **D**
Marks : **1**

Adda247 GET IT ON Google Play

Comprehension:

SubQuestion No : 31

Q.31

Ans

A.

B.

C.

D.

Question Type : **MCQ**
Question ID : **6306801157183**
Option 1 ID : **6306804547921**
Option 2 ID : **6306804547920**
Option 3 ID : **6306804547919**
Option 4 ID : **6306804547918**
Status : **Answered**
Chosen Option : **A**
Marks : **1**

Adda247 GET IT ON Google Play

Comprehension:

SubQuestion No : 32

Q.32

Ans

A.

B.

C.

D.

Question Type : **MCQ**
Question ID : **6306801157179**
Option 1 ID : **6306804547905**
Option 2 ID : **6306804547903**
Option 3 ID : **6306804547904**
Option 4 ID : **6306804547902**
Status : **Answered**
Chosen Option : **C**
Marks : **1**

Adda247 GET IT ON Google Play

Comprehension:

SubQuestion No : 33

Q.33

Ans

A.

B.

C. 511

D.

Question Type : **MCQ**
Question ID : **6306801157180**
Option 1 ID : **6306804547909**
Option 2 ID : **6306804547906**
Option 3 ID : **6306804547908**
Option 4 ID : **6306804547907**
Status : **Answered**
Chosen Option : **B**
Marks : **1**

Adda247 GET IT ON Google Play

Comprehension:

SubQuestion No : 34

Q.34

Ans

A.

B.

C.

D.

Question Type : **MCQ**
Question ID : **6306801157181**
Option 1 ID : **6306804547912**
Option 2 ID : **6306804547911**
Option 3 ID : **6306804547910**
Option 4 ID : **6306804547913**
Status : **Answered**
Chosen Option : **C**
Marks : **1**

Adda247 GET IT ON Google Play

Comprehension:

SubQuestion No : 35

Q.35

Ans

A.

B.

C.

D.

Question Type : **MCQ**
Question ID : **6306801157182**
Option 1 ID : **6306804547916**
Option 2 ID : **6306804547915**
Option 3 ID : **6306804547914**
Option 4 ID : **6306804547917**
Status : **Answered**
Chosen Option : **B**
Marks : **1**

Section : **General Science**

Adda247 GET IT ON Google Play

Q.1 In cell division, the phase that starts with karyokinesis and ends with cytokinesis, is known as _____.

Ans

A. M phase

B. Inter phase

C. G1 phase

D. Both G1 and G2 phases

Question Type : **MCQ**
Question ID : **630680679198**
Option 1 ID : **6306802660285**
Option 2 ID : **6306802660287**
Option 3 ID : **6306802660286**
Option 4 ID : **6306802660288**
Status : **Answered**
Chosen Option : **D**
Marks : **-0.25**

Q.2 Defence Research and Development Organisation (DRDO) has carried out successful maiden flight test of Long Range Glide Bomb (LRGB), _____, from Su-30 MK-I platform of the Indian Air Force (IAF).

Ans

A. Rakshak

B. Gaurav

C. Smiling Buddha

D. Shakti

Question Type : **MCQ**
Question ID : **6306801043335**
Option 1 ID : **6306804095499**
Option 2 ID : **6306804095497**
Option 3 ID : **6306804095500**
Option 4 ID : **6306804095498**
Status : **Answered**
Chosen Option : **A**
Marks : **-0.25**

Q.3 A harmonic (sinusoidal) wave travelling along a stretched string is an example of a _____ wave.

Ans

A. gravity

B. longitudinal

C. transverse

D. capillary

Question Type : **MCQ**
Question ID : **630680310236**
Option 1 ID : **6306801207075**
Option 2 ID : **6306801207073**
Option 3 ID : **6306801207074**
Option 4 ID : **6306801207076**
Status : **Answered**
Chosen Option : **C**
Marks : **1**

Adda247 GET IT ON Google Play

Q.4 Which of the following naturally contains oxalic acid?

Ans

A. Apples

B. Milk

C. Spinach

D. Vinegar

Question Type : **MCQ**
Question ID : **630680774562**
Option 1 ID : **6306803036130**
Option 2 ID : **6306803036127**
Option 3 ID : **6306803036128**
Option 4 ID : **6306803036129**
Status : **Answered**
Chosen Option : **C**
Marks : **1**

Q.5 The Defence Research and Development Organisation (DRDO) organised the _____ meeting in New Delhi on 09 May 2024. The meeting was held to review the status of induction of DRDO technologies into the _____, Police and National Disaster Response Force (NDRF) under the Ministry of Home Affairs (MHA).

Ans

A. 6th Technology Council; Air Force

B. 8th Technology Council; Central Armed Police Force

C. 10th Technology Council; Armed Forces

D. 9th Technology Council; Police Forces

Question Type : **MCQ**
Question ID : **6306801046962**
Option 1 ID : **6306804109973**
Option 2 ID : **6306804109971**
Option 3 ID : **6306804109970**
Option 4 ID : **6306804109972**
Status : **Answered**
Chosen Option : **B**
Marks : **1**

Q.6 Which of the following plants of the Fabaceae family is widely used as fodder and a leafy vegetable for human consumption?

Ans

A. Crotalaria juncea

B. Gloriosa superba

C. Asparagus officinalis

D. Trifolium repens

Question Type : **MCQ**
Question ID : **630680711294**
Option 1 ID : **6306802786834**
Option 2 ID : **6306802786836**
Option 3 ID : **6306802786835**
Option 4 ID : **6306802786833**
Status : **Answered**
Chosen Option : **C**
Marks : **-0.25**

Adda247 GET IT ON Google Play

Q.7 In August 2023, a Tractor named CSIR PRIMA ET11 was launched. What fuel does it run on?

Ans

A. Electricity

B. Hydrogen

C. Hybrid

D. CNG

Question Type : **MCQ**
Question ID : **630680750905**
Option 1 ID : **6306802943048**
Option 2 ID : **6306802943047**
Option 3 ID : **6306802943049**
Option 4 ID : **6306802943046**
Status : **Answered**
Chosen Option : **B**
Marks : **-0.25**

Q.8 Which plant hormone is responsible for inhibiting growth and promoting dormancy during stressful conditions?

Ans

A. Gibberellin

B. Cytokinin

C. Auxin

D. Abscisic acid

Question Type : **MCQ**
Question ID : **630680618991**
Option 1 ID : **6306802422240**
Option 2 ID : **6306802422243**
Option 3 ID : **6306802422242**
Option 4 ID : **6306802422241**
Status : **Answered**
Chosen Option : **D**
Marks : **1**

Q.9 DRDO conducted the first successful flight test of the indigenously developed _____ with Multiple Independently Targetable Re-Entry Vehicle (MIRV) technology.
The flight test named Mission Divyastra was carried out from the _____ island in Odisha.

Ans

A. Prithvi I; Kadmat

B. Agni-5 missile; Dr. APJ Abdul Kalam

C. Dhanush; Agatti

D. Prahaar; Great Nicobar

Question Type : **MCQ**
Question ID : **6306801047716**
Option 1 ID : **6306804112922**
Option 2 ID : **6306804112921**
Option 3 ID : **6306804112924**
Option 4 ID : **6306804112923**
Status : **Answered**
Chosen Option : **B**
Marks : **1**

Adda247 GET IT ON Google Play

Q.10 The value of magnetic field at the centre of a circular loop is _____.

Ans

A.

B.

C.

D.

Question Type : **MCQ**
Question ID : **630680764415**
Option 1 ID : **6306802996201**
Option 2 ID : **6306802996200**
Option 3 ID : **6306802996199**
Option 4 ID : **6306802996202**
Status : **Answered**
Chosen Option : **B**
Marks : **-0.25**

Section : **Current Events**

Q.11 Who among the following inaugurated India's first underwater metro line in Kolkata on 6 March 2024?

Ans

A. Mamata Banerjee

B. Amit Shah

C. Narendra Modi

D. Droupadi Murmu

Question Type : **MCQ**
Question ID : **630680884925**
Option 1 ID : **6306803465569**
Option 2 ID : **6306803465572**
Option 3 ID : **6306803465571**
Option 4 ID : **6306803465570**
Status : **Answered**
Chosen Option : **C**
Marks : **1**

Adda247 GET IT ON Google Play

Q.12 Which of the following amounts was approved by the union cabinet for India AI Mission in March 2024?

Ans

A. ₹10,372 crore

B. ₹12,932 crore

C. ₹11,732 crore

D. ₹9,732 crore

Question Type : **MCQ**
Question ID : **6306801050060**
Option 1 ID : **6306804122590**
Option 2 ID : **6306804122589**
Option 3 ID : **6306804122592**
Option 4 ID : **6306804122591**
Status : **Answered**
Chosen Option : **C**
Marks : **-0.25**

Q.13 Which company in the neurotechnology field implanted the first computer chip in a human brain in 2024?

Ans

A. Neuralink

B. Blackrock Neurotech

C. Neurable

D. Flow Neuroscience

Question Type : **MCQ**
Question ID : **6306801062191**
Option 1 ID : **6306804171153**
Option 2 ID : **6306804171154**
Option 3 ID : **6306804171156**
Option 4 ID : **6306804171155**
Status : **Answered**
Chosen Option : **A**
Marks : **1**

Q.14 In February 2024, the then Union Minister for Youth Affairs and Sports, Anurag Singh Thakur, kicked off the Bay of Bengal Initiative for Multi-Sectoral Technical and Economic Cooperation (BIMSTEC) Aquatics Championships, 2024, in which city?

Ans

A. Hyderabad

B. Chennai

C. Kolkata

D. New Delhi

Question Type : **MCQ**
Question ID : **630680624984**
Option 1 ID : **6306802446093**
Option 2 ID : **6306802446091**
Option 3 ID : **6306802446090**
Option 4 ID : **6306802446092**
Status : **Answered**
Chosen Option : **D**
Marks : **1**

Adda247 GET IT ON Google Play

Q.15 In 2024, Belarus joined the Shanghai Cooperation Organisation (SCO), becoming its _____ member state.

Ans

A. 9th

B. 11th

C. 10th

D. 8th

Question Type : **MCQ**
Question ID : **6306801057029**
Option 1 ID : **6306804150542**
Option 2 ID : **6306804150544**
Option 3 ID : **6306804150543**
Option 4 ID : **6306804150541**
Status : **Answered**
Chosen Option : **C**
Marks : **1**

Q.16 Which Indian player has won the Federation Internationale des Echecs (FIDE) Candidates Chess Tournament 2024?

Ans

A. Abhijeet Gupta

B. D Gukesh

C. Surya Shekhar Ganguly

D. Aravindh Chithambaram

Question Type : **MCQ**
Question ID : **6306801050030**
Option 1 ID : **6306804122472**
Option 2 ID : **6306804122470**
Option 3 ID : **6306804122469**
Option 4 ID : **6306804122471**
Status : **Answered**
Chosen Option : **B**
Marks : **1**

Q.17 How many seats were won by Telugu Desam Party (TDP) in Lok Sabha elections 2024 in the state of Andhra Pradesh?

Ans

A. 21

B. 12

C. 16

D. 10

Question Type : **MCQ**
Question ID : **6306801050034**
Option 1 ID : **6306804122486**
Option 2 ID : **6306804122485**
Option 3 ID : **6306804122487**
Option 4 ID : **6306804122488**
Status : **Answered**
Chosen Option : **C**
Marks : **1**

Adda247 GET IT ON Google Play

Q.18 Which Indian film was honoured with the Grand Prix at the Cannes Film Festival in 2024?

Ans

A. All We Imagine as Light

B. Anora

C. Emilia Perez

D. Norah

Question Type : **MCQ**
Question ID : **6306801064705**
Option 1 ID : **6306804181130**
Option 2 ID : **6306804181129**
Option 3 ID : **6306804181131**
Option 4 ID : **6306804181132**
Status : **Answered**
Chosen Option : **A**
Marks : **1**

Q.19 Which nation served as the host for the 50th G7 leaders' summit in 2024?

Ans

A. Canada

B. Italy

C. Japan

D. France

Question Type : **MCQ**
Question ID : **6306801062229**
Option 1 ID : **6306804171298**
Option 2 ID : **6306804171297**
Option 3 ID : **6306804171299**
Option 4 ID : **6306804171300**
Status : **Answered**
Chosen Option : **B**
Marks : **1**

Q.20 Which of the following countries has been announced as the Chair of the International Sugar Organization (ISO) for the year 2024?

Ans

A. Thailand

B. Brazil

C. Australia

D. India

Question Type : **MCQ**
Question ID : **6306801057038**
Option 1 ID : **6306804150587**
Option 2 ID : **6306804150585**
Option 3 ID : **6306804150588**
Option 4 ID : **6306804150586**
Status : **Answered**
Chosen Option : **D**
Marks : **1**

Section : **History of India**

Adda247 GET IT ON Google Play

Q.21 Which of the following Governor Generals forced the Nizam of Hyderabad to give away Berar, a cotton producing area?

Ans

A. Lord Auckland

B. Lord Dalhousie

C. Lord Wellesly

D. Lord William Bentinck

Question Type : **MCQ**
Question ID : **630680577860**
Option 1 ID : **6306802260287**
Option 2 ID : **6306802260288**
Option 3 ID : **6306802260285**
Option 4 ID : **6306802260286**
Status : **Answered**
Chosen Option : **B**
Marks : **1**

Q.22 Which Act is known as the Montague-Chelmsford Reforms?

Ans

A. The Indian Councils Act of 1909

B. The Government of India Act of 1919

C. The Indian Councils Act 1892

D. The Government of India Act of 1935

Question Type : **MCQ**
Question ID : **630680656240**
Option 1 ID : **6306802568908**
Option 2 ID : **6306802568907**
Option 3 ID : **6306802568909**
Option 4 ID : **6306802568906**
Status : **Answered**
Chosen Option : **B**
Marks : **1**

Q.23 What was Diwan-i-Arz during the period of Delhi Sultanate?

Ans

A. Department of Military & Security

B. Department of Justice

C. Department of Foreign Ministry

D. Department of trade

Question Type : **MCQ**
Question ID : **63068091323**
Option 1 ID : **630680354027**
Option 2 ID : **630680354028**
Option 3 ID : **630680354029**
Option 4 ID : **630680354026**
Status : **Answered**
Chosen Option : **A**
Marks : **1**

Adda247 GET IT ON Google Play

Q.24 Which of the following is the only epigraphical evidence available about Chandragupta Maurya?

Ans

A. Mandsaur inscription of King Kumaragupta

B. Eran inscription of King Bhanugupta

C. Hathigumpha inscription of King Kharavela

D. Junagarh inscription of King Rudradaman

Question Type : **MCQ**
Question ID : **630680184268**
Option 1 ID : **630680714084**
Option 2 ID : **630680714081**
Option 3 ID : **630680714083**
Option 4 ID : **630680714082**
Status : **Answered**
Chosen Option : **B**
Marks : **-0.25**

Q.25 Who among the following occupied the Jharghati Pass in January 1958, which had been blocked by Uddant Sai, the brother of Surendra Sai?

Ans

A. John Shore

B. Sir George Barlow

C. James Broun-Ramsay

D. Major Bates

Question Type : **MCQ**
Question ID : **6306801135522**
Option 1 ID : **6306804462247**
Option 2 ID : **6306804462249**
Option 3 ID : **6306804462248**
Option 4 ID : **6306804462246**
Status : **Answered**
Chosen Option : **A**
Marks : **-0.25**

Q.26 In which year was 'Poona Sarvajanik Sabha' found?

Ans

A. 1868

B. 1869

C. 1870

D. 1867

Question Type : **MCQ**
Question ID : **630680653746**
Option 1 ID : **6306802559400**
Option 2 ID : **6306802559398**
Option 3 ID : **6306802559399**
Option 4 ID : **6306802559401**
Status : **Answered**
Chosen Option : **A**
Marks : **-0.25**

Q.27 Which of the following faiths was followed by the Lingayats?

Ans
A. Shaivism
B. Buddhism
C. Vaishnavism
D. Jainism

Question Type : **MCQ**
Question ID : **630680571575**
Option 1 ID : **6306802235342**
Option 2 ID : **6306802235344**
Option 3 ID : **6306802235341**
Option 4 ID : **6306802235343**
Status : **Answered**
Chosen Option : **D**
Marks : **-0.25**

Q.28 Which of the following were the earliest caves hewn out from rocks during the Mauryan period?

Ans
A. Hathigumpha
B. Nagarjuni
C. Barabar
D. Lomasha

Question Type : **MCQ**
Question ID : **630680571262**
Option 1 ID : **6306802234088**
Option 2 ID : **6306802234085**
Option 3 ID : **6306802234087**
Option 4 ID : **6306802234086**
Status : **Answered**
Chosen Option : **A**
Marks : **-0.25**

Q.29 Who separated the Judiciary from Executive in 1793?

Ans
A. Lord Dalhousie
B. Lord Dufferin
C. Warren Hastings
D. Lord Cornwallis

Question Type : **MCQ**
Question ID : **630680656233**
Option 1 ID : **6306802568876**
Option 2 ID : **6306802568878**
Option 3 ID : **6306802568875**
Option 4 ID : **6306802568877**
Status : **Answered**
Chosen Option : **C**
Marks : **-0.25**

Adda247 GET IT ON Google Play

Q.30 Which of the following Commanders of the British army recaptured Jhansi in 1858?

Ans

A. Hugh Wheeler

B. Colin Campbell

C. Henry Lawrence

D. Hugh Rose

Question Type : **MCQ**
Question ID : **630680577884**
Option 1 ID : **6306802260382**
Option 2 ID : **6306802260381**
Option 3 ID : **6306802260384**
Option 4 ID : **6306802260383**
Status : **Answered**
Chosen Option : **C**
Marks : **-0.25**

Section : **Geography**

Q.31 Silver firs, junipers and birch are found in which of the following regions?

Ans

A. The Himalayas

B. The Peninsular Plateau

C. The Thar desert

D. The Western Ghats

Question Type : **MCQ**
Question ID : **630680700378**
Option 1 ID : **6306802743492**
Option 2 ID : **6306802743489**
Option 3 ID : **6306802743490**
Option 4 ID : **6306802743491**
Status : **Answered**
Chosen Option : **A**
Marks : **1**

Q.32 In which state is Lehragaga Compressed Bio Gas (CBG) plant located?

Ans

A. Madhya Pradesh

B. Assam

C. Andhra Pradesh

D. Punjab

Question Type : **MCQ**
Question ID : **630680652063**
Option 1 ID : **6306802552775**
Option 2 ID : **6306802552777**
Option 3 ID : **6306802552776**
Option 4 ID : **6306802552774**
Status : **Answered**
Chosen Option : **B**
Marks : **-0.25**

Adda247 GET IT ON Google Play

Q.33 The Congo rainforest of Central Africa is located in which of the following regions of earth?

Ans

A. Temperate regions

B. Polar regions

C. Tropical regions

D. Equatorial regions

Question Type : **MCQ**
Question ID : **6306801077539**
Option 1 ID : **6306804232157**
Option 2 ID : **6306804232156**
Option 3 ID : **6306804232155**
Option 4 ID : **6306804232154**
Status : **Answered**
Chosen Option : **D**
Marks : **1**

Q.34 The Jhunjhunu district of Rajasthan is famous for which of the following minerals?

Ans

A. Coal

B. Mica

C. Copper

D. Manganese

Question Type : **MCQ**
Question ID : **630680651999**
Option 1 ID : **6306802552523**
Option 2 ID : **6306802552525**
Option 3 ID : **6306802552522**
Option 4 ID : **6306802552524**
Status : **Answered**
Chosen Option : **B**
Marks : **-0.25**

Q.35 In which of the following years, were the state governments in India asked to create climate change action plans, that aligned with the National Action Plan?

Ans

A. January 2005

B. December 2012

C. March 2015

D. August 2009

Question Type : **MCQ**
Question ID : **630680682395**
Option 1 ID : **6306802672337**
Option 2 ID : **6306802672339**
Option 3 ID : **6306803355266**
Option 4 ID : **6306802672338**
Status : **Answered**
Chosen Option : **B**
Marks : **-0.25**

Adda247 GET IT ON Google Play

Q.36 Which of the following areas of Gujarat is a biogeographical province of the Indian Desert?

Ans

A. The Rann of Kutch

B. Barda Wildlife Sanctuary

C. Velavadar National Park

D. Gir National Park

Question Type : **MCQ**
Question ID : **6306801074813**
Option 1 ID : **6306804221437**
Option 2 ID : **6306804221440**
Option 3 ID : **6306804221439**
Option 4 ID : **6306804221438**
Status : **Answered**
Chosen Option : **D**
Marks : **-0.25**

Q.37 Which of the following statements is FALSE about the Tropical Evergreen Forests of the Western Ghats?

Ans

A. Trees in these forests reach great heights, up to 60 metres or more.

B. Trees shed their leaves at specific times of the year.

C. They require annual precipitation of over 200 cm.

D. They have a well-stratified structure with layers closer to the ground.

Question Type : **MCQ**
Question ID : **630680700379**
Option 1 ID : **6306802743494**
Option 2 ID : **6306802743495**
Option 3 ID : **6306802743496**
Option 4 ID : **6306802743493**
Status : **Answered**
Chosen Option : **B**
Marks : **1**

Q.38 In the Cold weather season which part of India has moderate temperature?

Ans

A. Himalayas region

B. Indian desert

C. Most part of northern India

D. Coastal region

Question Type : **MCQ**
Question ID : **630680809995**
Option 1 ID : **6306803173524**
Option 2 ID : **6306803173525**
Option 3 ID : **6306803173523**
Option 4 ID : **6306803173526**
Status : **Answered**
Chosen Option : **D**
Marks : **1**

Adda247 GET IT ON Google Play

Q.39 Climate refers to the sum total of weather conditions and variations over a large area for _____.

Ans

A. a brief period of time

B. an extended period (more than thirty years)

C. a variable time frame

D. a moderate duration (between one to ten years)

Question Type : **MCQ**
Question ID : **630680682337**
Option 1 ID : **6306802672105**
Option 2 ID : **6306802672107**
Option 3 ID : **6306802672108**
Option 4 ID : **6306802672106**
Status : **Answered**
Chosen Option : **B**
Marks : **1**

Q.40 In which of the following ways does the uneven distribution of energy resources across India impact regional economic disparities?

Ans

A. It leads to higher energy prices nationwide.

B. It fosters equal economic development across all regions.

C. It creates economic opportunities in resource-rich regions while leaving others underdeveloped.

D. It has no significant impact on regional economies.

Question Type : **MCQ**
Question ID : **630680860486**
Option 1 ID : **6306803369861**
Option 2 ID : **6306803369863**
Option 3 ID : **6306803369862**
Option 4 ID : **6306803369864**
Status : **Answered**
Chosen Option : **C**
Marks : **1**

Section : **Indian polity and Economy**

Q.41 In CNG, methane gas is compressed to less than _____ of its volume.

Ans

A. 1%

B. 10%

C. 3%

D. 5%

Question Type : **MCQ**
Question ID : **630680302491**
Option 1 ID : **6306801176634**
Option 2 ID : **6306801176637**
Option 3 ID : **6306801176635**
Option 4 ID : **6306801176636**
Status : **Answered**
Chosen Option : **A**
Marks : **1**

Adda247 GET IT ON Google Play

Q.42 Yashwant Sagar is one of the most important birding sites in India. In which state is it located?

Ans

A. Punjab

B. Madhya Pradesh

C. Karnataka

D. Odisha

Question Type : **MCQ**
Question ID : **630680302492**
Option 1 ID : **6306801176641**
Option 2 ID : **6306801176639**
Option 3 ID : **6306801176638**
Option 4 ID : **6306801176640**
Status : **Answered**
Chosen Option : **A**
Marks : **-0.25**

Q.43 How much funding has been allocated for urban development in the Odisha State Budget 2023-24?

Ans

A. ₹4,906 crore

B. ₹5,005 crore

C. ₹6,006 crore

D. ₹5,506 crore

Question Type : **MCQ**
Question ID : **6306801146945**
Option 1 ID : **6306804507915**
Option 2 ID : **6306804507918**
Option 3 ID : **6306804507917**
Option 4 ID : **6306804507916**
Status : **Answered**
Chosen Option : **D**
Marks : **-0.25**

Q.44 What is the maximum strength of the Lok Sabha as envisaged by the Constitution of India?

Ans

A. 545

B. 560

C. 500

D. 552

Question Type : **MCQ**
Question ID : **630680810219**
Option 1 ID : **6306803174412**
Option 2 ID : **6306803174414**
Option 3 ID : **6306803174411**
Option 4 ID : **6306803174413**
Status : **Answered**
Chosen Option : **D**
Marks : **1**

Adda247 GET IT ON Google Play

Q.45 The Swaran Singh committee of 1976 has suggested the addition of (the) _____ in the Indian Constitution.

Ans

A. Citizenship Act

B. Fundamental Duties

C. Fundamental Rights

D. Emergency Provisions

Question Type : **MCQ**
Question ID : **6306801125653**
Option 1 ID : **6306804422816**
Option 2 ID : **6306804422814**
Option 3 ID : **6306804422813**
Option 4 ID : **6306804422815**
Status : **Answered**
Chosen Option : **B**
Marks : **1**

Q.46 Ozone depletion is due to the high levels of chlorine and bromine compounds in the _____.

Ans

A. mesosphere

B. stratosphere

C. thermosphere

D. troposphere

Question Type : **MCQ**
Question ID : **63068089862**
Option 1 ID : **630680348223**
Option 2 ID : **630680348222**
Option 3 ID : **630680348225**
Option 4 ID : **630680348224**
Status : **Answered**
Chosen Option : **B**
Marks : **1**

Q.47 How many Lok Sabha seats are there in the state of Odisha?

Ans

A. 33

B. 21

C. 30

D. 25

Question Type : **MCQ**
Question ID : **6306801126291**
Option 1 ID : **6306804425381**
Option 2 ID : **6306804425378**
Option 3 ID : **6306804425380**
Option 4 ID : **6306804425379**
Status : **Answered**
Chosen Option : **B**
Marks : **1**

Adda247 GET IT ON Google Play

Q.48 The procedure by which the government sells its assets is called _____.

Ans

A. Liberalisation

B. Privatisation

C. Investment

D. Globalisation

Question Type : **MCQ**
Question ID : **630680694322**
Option 1 ID : **6306802719568**
Option 2 ID : **6306802719569**
Option 3 ID : **6306802719571**
Option 4 ID : **6306802719570**
Status : **Answered**
Chosen Option : **B**
Marks : **1**

Q.49 What was the reason given by the Supreme Court for declaring Part IX-B of the Constitution, related to cooperative societies, unconstitutional?

Ans

A. It violated fundamental rights.

B. It was against public policy.

C. It conflicted with other constitutional provisions.

D. It was not ratified by at least half of the states.

Question Type : **MCQ**
Question ID : **6306801044826**
Option 1 ID : **6306804101456**
Option 2 ID : **6306804101459**
Option 3 ID : **6306804101458**
Option 4 ID : **6306804101457**
Status : **Answered**
Chosen Option : **C**
Marks : **-0.25**

Q.50 The Fundamental Duty to 'develop the scientific temper, humanism and spirit of inquiry and reform':

Ans

A. encourages a rational and questioning approach among citizens

B. mandates formal education in science for all citizens

C. requires the government to fund scientific research

D. applies only to those in scientific professions

Question Type : **MCQ**
Question ID : **630680783786**
Option 1 ID : **6306803071512**
Option 2 ID : **6306803071511**
Option 3 ID : **6306803071513**
Option 4 ID : **6306803071514**
Status : **Answered**
Chosen Option : **A**
Marks : **1**

Section : **Mental ability**

Adda247 GET IT ON Google Play

Q.51 Refer to the given letter, symbol series and answer the question that follows. Counting to be done from left to right only.

(Left) & 6 @ 3 Ω 9 # £ 8 $ % 4 5 7 & 1 * 2 (Right)

How many such numbers are there, each of which is immediately preceded by a symbol and also immediately followed by a number?

Ans

A. 1

B. 3

C. 2

D. 0

Question Type : **MCQ**
Question ID : **630680959416**
Option 1 ID : **6306803761451**
Option 2 ID : **6306803761453**
Option 3 ID : **6306803761452**
Option 4 ID : **6306803761450**
Status : **Answered**
Chosen Option : **A**
Marks : **1**

Q.52 K is the son of M. L is the wife of K. J is the son of L. P is married to M. How is J related to M?

Ans

A. Son's son

B. Husband

C. Father

D. Son

Question Type : **MCQ**
Question ID : **630680287548**
Option 1 ID : **6306801118102**
Option 2 ID : **6306801118100**
Option 3 ID : **6306801118101**
Option 4 ID : **6306801118099**
Status : **Answered**
Chosen Option : **A**
Marks : **1**

Adda247 GET IT ON Google Play

Q.53 Read the given statements and conclusions carefully. Assuming that the information given in the statements is true, even if it appears to be at variance with commonly known facts, decide which of the given conclusion(s) logically follow(s) from the statements.

Statements:
All jacks are kings.
All kings are queens.

Conclusions:
(I) Some queens are jacks.
(II) All jacks are queens.

Ans

A. Only conclusion (I) follows.

B. Only conclusion (II) follows.

C. Both conclusions (I) and (II) follow.

D. Neither conclusion (I) nor (II) follows.

Question Type : **MCQ**
Question ID : **630680917799**
Option 1 ID : **6306803596361**
Option 2 ID : **6306803596362**
Option 3 ID : **6306803596364**
Option 4 ID : **6306803596363**
Status : **Answered**
Chosen Option : **C**
Marks : **1**

Q.54 In a certain code language, 'making a pie' is coded as 'mo dz bw' and 'stop making noise' is coded as 'hp km dz'. How is 'making' coded in the given language?

Ans

A. dz

B. bw

C. hp

D. mo

Question Type : **MCQ**
Question ID : **630680909911**
Option 1 ID : **6306803564591**
Option 2 ID : **6306803564590**
Option 3 ID : **6306803564592**
Option 4 ID : **6306803564593**
Status : **Answered**
Chosen Option : **A**
Marks : **1**

Adda247 GET IT ON Google Play

Q.55 **Each of E, F, G, I, K, L and M has an exam on a different day of a week starting from Monday and ending on Sunday of the same week. Only three people have the exam between F and L. Only three people have the exam between K and E. G has the exam on some day before I and on some day after M. Only E has the exam after L. How many people have the exam after K?**

Ans

A. Four

B. One

C. Two

D. Three

Question Type : **MCQ**
Question ID : **630680916246**
Option 1 ID : **6306803590121**
Option 2 ID : **6306803590118**
Option 3 ID : **6306803590119**
Option 4 ID : **6306803590120**
Status : **Answered**
Chosen Option : **A**
Marks : **1**

Q.56 **Refer to the following number, symbol series and answer the question. Counting to be done from left to right only.**
(Left) # % 5 4 3 2 1 @ % # * 6 $ 9 8 % $ 1 5 6 4 2 (Right)
How many such numbers are there each of which is immediately preceded by a symbol and also immediately followed by another symbol?

Ans

A. Zero

B. One

C. Four

D. Two

Question Type : **MCQ**
Question ID : **630680375964**
Option 1 ID : **6306801464929**
Option 2 ID : **6306801464927**
Option 3 ID : **6306801464930**
Option 4 ID : **6306801464928**
Status : **Answered**
Chosen Option : **B**
Marks : **1**

Q.57 **Each of P, Q, R, S, T, U and V has an exam on a different day of a week starting from Monday and ending on Sunday of the same week. R has an exam on Thursday. T has an exam immediately before R, and V has an exam immediately after R. Only three people have an exam between S and P. U has an exam immediately after P. Who has an exam on Tuesday?**

Ans

A. Q

B. U

C. S

D. V

Question Type : **MCQ**
Question ID : **630680908584**
Option 1 ID : **6306803559407**
Option 2 ID : **6306803559408**
Option 3 ID : **6306803559406**
Option 4 ID : **6306803559409**
Status : **Answered**
Chosen Option : **C**
Marks : **1**

Q.58 **In a certain code language,**

A + B means 'A is the husband of B',
A – B means 'A is the son of B',
A x B means 'A is the daughter of B' and
A ÷ B means 'A is the sister of B'.

Based on the above, how is P related to T if 'P x Q ÷ R – S + T'?

Ans

A. Father's mother

B. Sister's daughter

C. Daughter's daughter

D. Mother's sister

Question Type : **MCQ**
Question ID : **630680732897**
Option 1 ID : **6306802872398**
Option 2 ID : **6306802872399**
Option 3 ID : **6306802872400**
Option 4 ID : **6306802872397**
Status : **Answered**
Chosen Option : **C**
Marks : **1**

Adda247 GET IT ON Google Play

Q.59 **Ali starts from Point A and drives 21 km towards the East. He then takes a right turn, drives 11 km, turns right and drives 23 km. He then takes a right turn and drives 12 km. He takes a final right turn, drives 2 km and stops at Point P. How far (shortest distance) and towards which direction should he drive in order to reach Point A again? (All turns are 90 degrees turns only unless specified)**

Ans

A. 1 km to the North

B. 2 km to the North

C. 1 km to the South

D. 2 km to the South

Question Type : **MCQ**
Question ID : **630680757055**
Option 1 ID : **6306802967195**
Option 2 ID : **6306802967193**
Option 3 ID : **6306802967194**
Option 4 ID : **6306802967192**
Status : **Answered**
Chosen Option : **C**
Marks : **1**

Q.60 **Isha starts from Point A and drives 5 km towards the East. She then takes a left turn, drives 7 km, turns left and drives 9 km. She then takes a left turn and drives 12 km. She takes a final left turn, drives 4 km and stops at Point P. How far (shortest distance) and towards which direction should she drive in order to reach Point A again? (All turns are 90 degrees turns only unless specified)**

Ans

A. 4 km to the East

B. 3 km to the West

C. 5 km to the North

D. 2 km to the North

Question Type : **MCQ**
Question ID : **630680757063**
Option 1 ID : **6306802967230**
Option 2 ID : **6306802967229**
Option 3 ID : **6306802967231**
Option 4 ID : **6306802967228**
Status : **Answered**
Chosen Option : **C**
Marks : **1**

Section : **Numerical ability test**

Q.61 The smallest natural number which is divisible by 26, 20, 40 and 13 is:

Ans

A. 538

B. 442

C. 545

D. 520

Question Type : **MCQ**
Question ID : **630680788849**
Option 1 ID : **6306803091177**
Option 2 ID : **6306803091178**
Option 3 ID : **6306803091179**
Option 4 ID : **6306803091176**
Status : **Answered**
Chosen Option : **D**
Marks : **1**

Q.62 Write the expanded form of $(5a + 4b + 3c)^2$.

Ans

A. $25a^2 + 16b^2 + 9c^2 + 44ab + 24bc + 30ac$

B. $25a^2 + 16b^2 + 9c^2 + 40ab + 19bc + 30ac$

C. $25a^2 + 16b^2 + 9c^2 + 40ab + 24bc + 30ac$

D. $25a^2 + 16b^2 + 9c^2 + 40ab + 24bc + 40ac$

Question Type : **MCQ**
Question ID : **630680827371**
Option 1 ID : **6306803240820**
Option 2 ID : **6306803240822**
Option 3 ID : **6306803240819**
Option 4 ID : **6306803240821**
Status : **Answered**
Chosen Option : **C**
Marks : **1**

Q.63 A shopkeeper marks an article at ₹x and offers a discount of 60% on it. He sells it for ₹442 after charging VAT of 30% on the discounted price. What is the value of ₹ x?

Ans

A. ₹1000

B. ₹800

C. ₹850

D. ₹1100

Question Type : **MCQ**
Question ID : **630680844492**
Option 1 ID : **6306803307897**
Option 2 ID : **6306803307895**
Option 3 ID : **6306803307894**
Option 4 ID : **6306803307896**
Status : **Answered**
Chosen Option : **C**
Marks : **1**

Adda247 GET IT ON Google Play

Q.64 The value of

Ans

A.

B.

C.

D.

Question Type : **MCQ**
Question ID : **630680704891**
Option 1 ID : **6306802761252**
Option 2 ID : **6306802761251**
Option 3 ID : **6306802761253**
Option 4 ID : **6306802761250**
Status : **Answered**
Chosen Option : **D**
Marks : **1**

Q.65 A and B can do a piece of work in 43 days and 3 days, respectively. The number of days [Correct to one decimal place] required to complete the work if both A and B work together is:

Ans

A. 0.4

B. 3.9

C. 2.8

D. 5.8

Question Type : **MCQ**
Question ID : **630680947927**
Option 1 ID : **6306803716402**
Option 2 ID : **6306803716401**
Option 3 ID : **6306803716400**
Option 4 ID : **6306803716403**
Status : **Answered**
Chosen Option : **C**
Marks : **1**

Adda247 GET IT ON Google Play

Q.66 **In the equation $3x^2 - 12x + b = 0$ with equal roots, if the positions of b and 12 are interchanged, then the roots of the new equation are _____.**

Ans

A. of opposite signs

B. positive and unequal

C. equal

D. negative and unequal

Question Type : **MCQ**
Question ID : **630680297295**
Option 1 ID : **6306801156647**
Option 2 ID : **6306801156648**
Option 3 ID : **6306801156650**
Option 4 ID : **6306801156649**
Status : **Answered**
Chosen Option : **B**
Marks : **-0.25**

Q.67 **There are 89 members in group A, 59 members in group B and 75 members in group C. All the members of these groups went to a restaurant. The average amount spent on each member of group A, B and C is ₹385, ₹277 and ₹131, respectively. The total average amount (in ₹) spent per member is:**

Ans

A. 275

B. 271

C. 266

D. 267

Question Type : **MCQ**
Question ID : **630680984910**
Option 1 ID : **6306803863759**
Option 2 ID : **6306803863757**
Option 3 ID : **6306803863760**
Option 4 ID : **6306803863758**
Status : **Answered**
Chosen Option : **B**
Marks : **1**

Q.68 **Kalpana and Sudha got 650 and 546 marks respectively in an examination. If Kalpana scored 50% marks, then what is the percentage of marks scored by Sudha?**

Ans

A. 39%

B. 42%

C. 45%

D. 40%

Question Type : **MCQ**
Question ID : **6306801021540**
Option 1 ID : **6306804009210**
Option 2 ID : **6306804009208**
Option 3 ID : **6306804009209**
Option 4 ID : **6306804009211**
Status : **Answered**
Chosen Option : **B**
Marks : **1**

Adda247 GET IT ON Google Play

Q.69 The speed of a stream is 8 km/h. A boat can go 19 km downstream and 9 km upstream in 4 hours. What is the speed (in km/h) of the boat in still water?

Ans

A. 3

B. 11

C. 13

D. 8

Question Type : **MCQ**
Question ID : **630680972553**
Option 1 ID : **6306803813989**
Option 2 ID : **6306803813987**
Option 3 ID : **6306803813988**
Option 4 ID : **6306803813990**
Status : **Answered**
Chosen Option : **B**
Marks : **1**

Q.70 Mohit invested a certain sum of money at 6% per annum simple interest. If he receives an interest of ₹41721 after 2 years, the sum (in ₹) he invested is:

Ans

A. 347768

B. 348439

C. 347675

D. 347404

Question Type : **MCQ**
Question ID : **630680808927**
Option 1 ID : **6306803169289**
Option 2 ID : **6306803169290**
Option 3 ID : **6306803169287**
Option 4 ID : **6306803169288**
Status : **Answered**
Chosen Option : **C**
Marks : **1**

Section : **Basic Computer literacy**

Q.71 Which of the following options in Windows 10 allows you to uninstall or change installed software applications?

Ans

A. Windows Update

B. Windows Installer

C. Task Manager

D. Control Panel

Question Type : **MCQ**
Question ID : **630680751470**
Option 1 ID : **6306802945313**
Option 2 ID : **6306802945312**
Option 3 ID : **6306802945311**
Option 4 ID : **6306802945310**
Status : **Answered**
Chosen Option : **A**
Marks : **-0.25**

Adda247 GET IT ON Google Play

Q.72 What are the correct steps to open the mouse settings directly in the Windows operating system?

(i) Press Win + I to open the Settings app directly.
(ii) Navigate to Devices from the menu.
(iii) Select Mouse from the given options.

Ans

A. (i), (ii), (iii)

B. (iii), (ii), (i)

C. (ii), (i), (iii)

D. (i), (iii), (ii)

Question Type : **MCQ**
Question ID : **630680906311**
Option 1 ID : **6306803550354**
Option 2 ID : **6306803550357**
Option 3 ID : **6306803550356**
Option 4 ID : **6306803550355**
Status : **Answered**
Chosen Option : **A**
Marks : **1**

Q.73 Which of the following is the correct method to change the height of a row in MS Excel?

Ans

A. Right-click on the column letter and select 'Row Height'.

B. Right-click on the row number and select 'Column Width'.

C. Press 'Ctrl + H'.

D. Drag the boundary below the row number to resize.

Question Type : **MCQ**
Question ID : **6306801052189**
Option 1 ID : **6306804131110**
Option 2 ID : **6306804131107**
Option 3 ID : **6306804131109**
Option 4 ID : **6306804131108**
Status : **Answered**
Chosen Option : **B**
Marks : **-0.25**

Q.74 Which of the following options is used to make the selected text bold in MS Word?

Ans

A. Ctrl + U

B. Ctrl + B

C. Ctrl + P

D. Ctrl + I

Question Type : **MCQ**
Question ID : **6306801052481**
Option 1 ID : **6306804132301**
Option 2 ID : **6306804132302**
Option 3 ID : **6306804132303**
Option 4 ID : **6306804132300**
Status : **Answered**
Chosen Option : **B**
Marks : **1**

Adda247 GET IT ON Google Play

Q.75 Which of the following statements best describes the difference between volatile and non-volatile memory?

Ans A. Volatile memory loses its data when the computer is turned off, while non-volatile memory retains its data.

B. Volatile memory is slower than non-volatile memory in data access.

C. Volatile memory is used for long-term storage, while non-volatile memory is used for temporary storage.

D. Volatile memory is more expensive than non-volatile memory.

Question Type : **MCQ**
Question ID : **6306801056062**
Option 1 ID : **6306804146754**
Option 2 ID : **6306804146755**
Option 3 ID : **6306804146756**
Option 4 ID : **6306804146757**
Status : **Answered**
Chosen Option : **A**
Marks : **1**

Q.76 Which of the following options allows you to choose the slide orientation (Portrait or Landscape) for your MS PowerPoint presentation in Office PowerPoint 2007?

Ans A. Go to the 'Design' tab -> Select 'Slide Orientation' -> Choose 'Portrait' or 'Landscape'

B. Go to the 'File' tab -> Choose 'Slide Orientation'

C. Go to the 'Insert' tab -> Select 'Orientation'

D. Go to the 'View' tab -> Click on 'Slide Orientation'

Question Type : **MCQ**
Question ID : **6306801049555**
Option 1 ID : **6306804120478**
Option 2 ID : **6306804120479**
Option 3 ID : **6306804120476**
Option 4 ID : **6306804120477**
Status : **Answered**
Chosen Option : **A**
Marks : **1**

Q.77 What is a .POTX file?

Ans A. Micro Powerful Processed Temporary File

B. Microsoft PowerPoint Presentation Template File

C. Microprocessor Powerful Processed Template File

D. Mini Processed Template Extension File

Question Type : **MCQ**
Question ID : **630680772435**
Option 1 ID : **6306803027745**
Option 2 ID : **6306803027744**
Option 3 ID : **6306803027747**
Option 4 ID : **6306803027746**
Status : **Answered**
Chosen Option : **C**
Marks : **-0.25**

Adda247 GET IT ON Google Play

Q.78 **Which of the following symbols is used to denote a relative cell reference in a formula in MS Excel?**

Ans
A. $
B. @
C. #
D. %

Question Type : **MCQ**
Question ID : **630680733718**
Option 1 ID : **6306802875697**
Option 2 ID : **6306802875696**
Option 3 ID : **6306802875698**
Option 4 ID : **6306802875695**
Status : **Answered**
Chosen Option : **A**
Marks : **1**

Q.79 **Which of the following statements accurately describes a key difference between enterprise application software and general-purpose application software?**

Ans
A. General-purpose application software is designed to support complex business processes, whereas enterprise application software is typically used for simpler tasks.
B. Enterprise application software often integrates multiple business functions across an organisation, while general-purpose application software focuses on individual tasks or users.
C. General-purpose application software can be customised extensively, while enterprise application software typically cannot be modified.
D. Enterprise application software is designed for individual users, while general-purpose software is intended for use by large organisations.

Question Type : **MCQ**
Question ID : **6306801057981**
Option 1 ID : **6306804154318**
Option 2 ID : **6306804154317**
Option 3 ID : **6306804154316**
Option 4 ID : **6306804154315**
Status : **Answered**
Chosen Option : **B**
Marks : **1**

Q.80 **How can you format text in Microsoft Word to make it bold?**

Ans
A. Select the text, go to the 'Delete' tab, and click 'Bold'
B. Select the text and press Ctrl + U
C. Select the text, go to the 'Home' tab, and click on the 'Bold' button
D. Select the text and press Ctrl + I

Question Type : **MCQ**
Question ID : **630680770595**
Option 1 ID : **6306803020284**
Option 2 ID : **6306803020283**
Option 3 ID : **6306803020282**
Option 4 ID : **6306803020281**
Status : **Answered**
Chosen Option : **C**
Marks : **1**